MATHS WEEK ENGLAND

| | | |
|---|---|---|
| Y | O | |
| H | A | |
| K | U | |

# Years 4 to 6

Here are some yohaku puzzles to celebrate Maths Week in England. To solve yohaku puzzles you must fill in the empty cells such that they give the sum or product shown in each row and column. The numbers in the cells must also satisfy the given conditions below each puzzle.

| | | |
|---|---|---|
| | | 67 |
| | | 63 |
| 64 | 66 | + |

Use four consecutive numbers.

| | | |
|---|---|---|
| | | 72 |
| | | 42 |
| 56 | 54 | × |

Use four consecutive numbers.

| | | |
|---|---|---|
| | | 36 |
| | | 40 |
| 60 | 24 | × |

Sum of 4 cells is 28.

| | | |
|---|---|---|
| | | 20 |
| | | 14 |
| 10 | 24 | + |

Use four different prime numbers.

| | | | |
|---|---|---|---|
| | | | 9 |
| | | | 20 |
| | | | 16 |
| 7 | 16 | 22 | + |

Use nine consecutive numbers.

| | | | |
|---|---|---|---|
| | | | 43 |
| | | | 53 |
| | | | 21 |
| 49 | 37 | 31 | + |

Use nine consecutive odd numbers.